Edge reconstruction puzzles.

1.

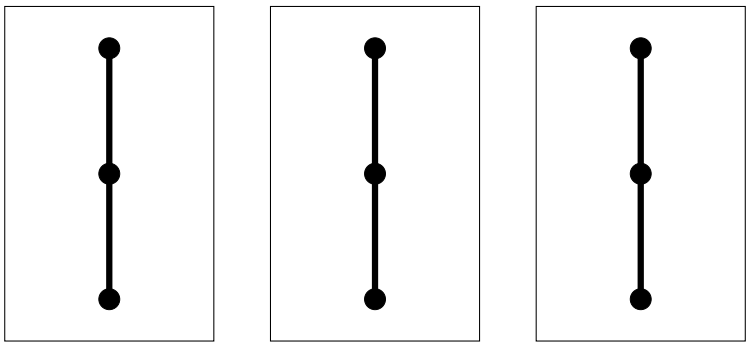

Reconstruct a graph from the following one edge deleted subgraphs.

2.

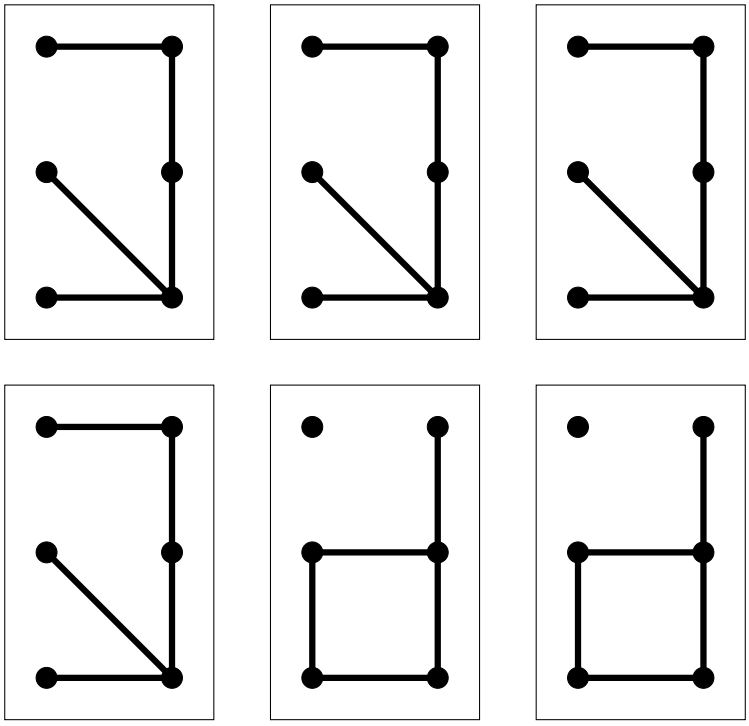

(Matthew Sequin) Reconstruct a graph from the following one edge deleted subgraphs.

3.

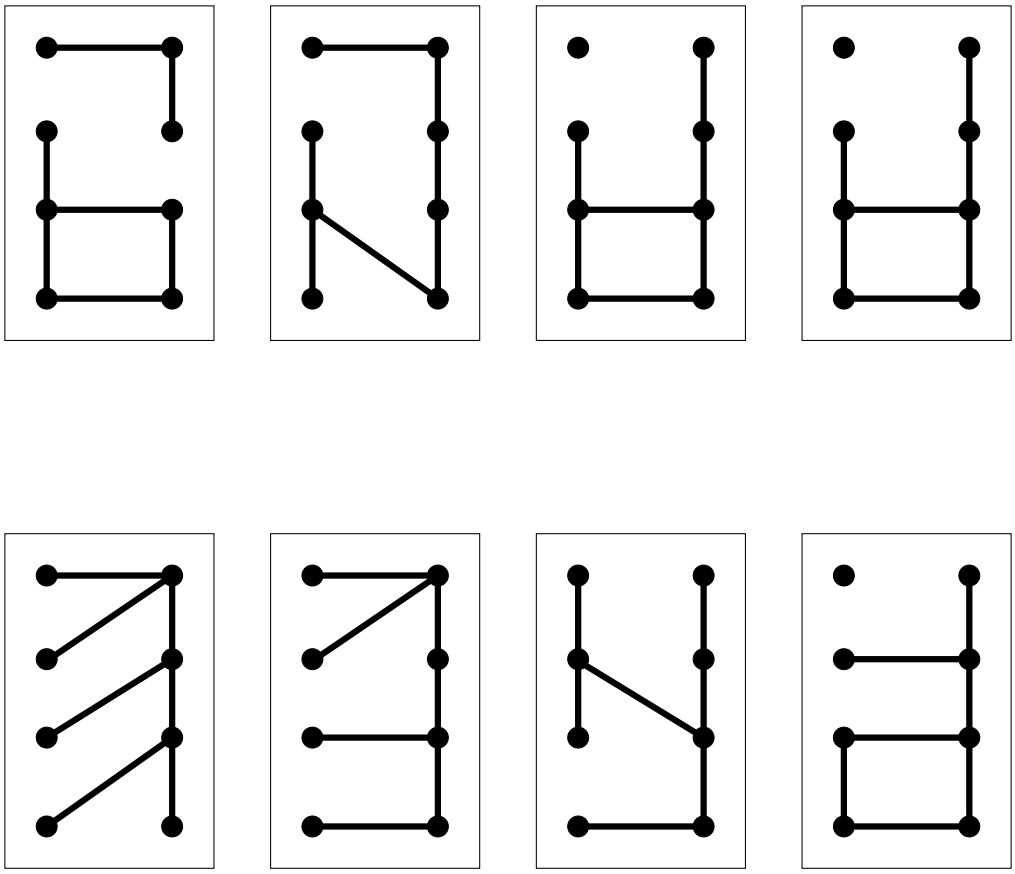

(Dong Du) Reconstruct a graph from the following one edge deleted subgraphs.

4.

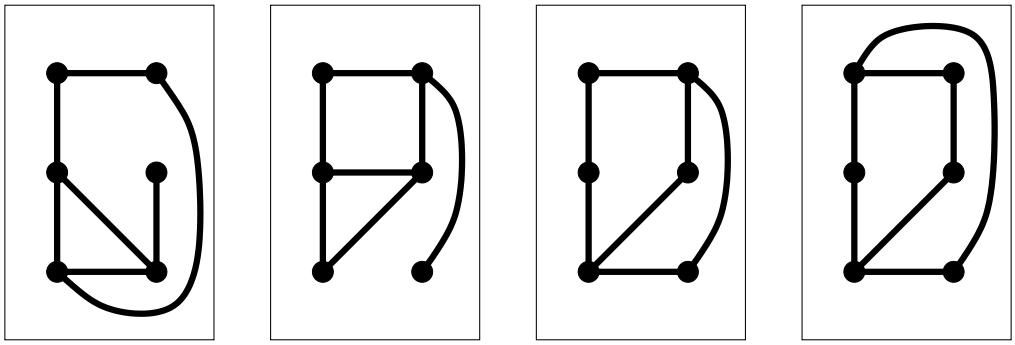

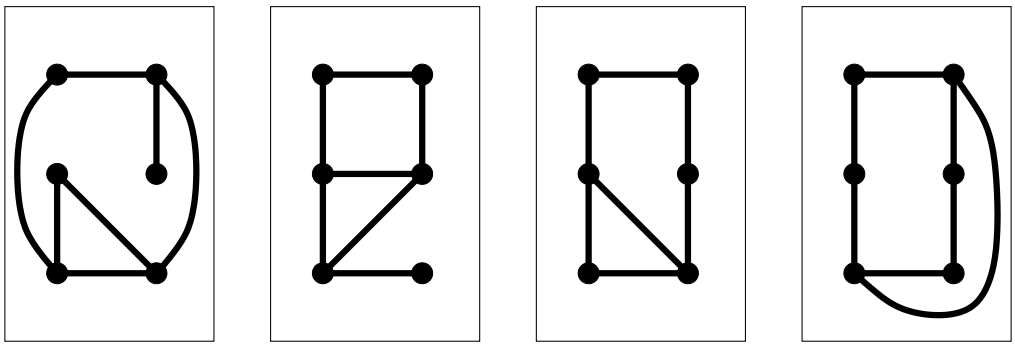

(Douglas Schaefer) Reconstruct a graph from the following one edge deleted subgraphs.

5.

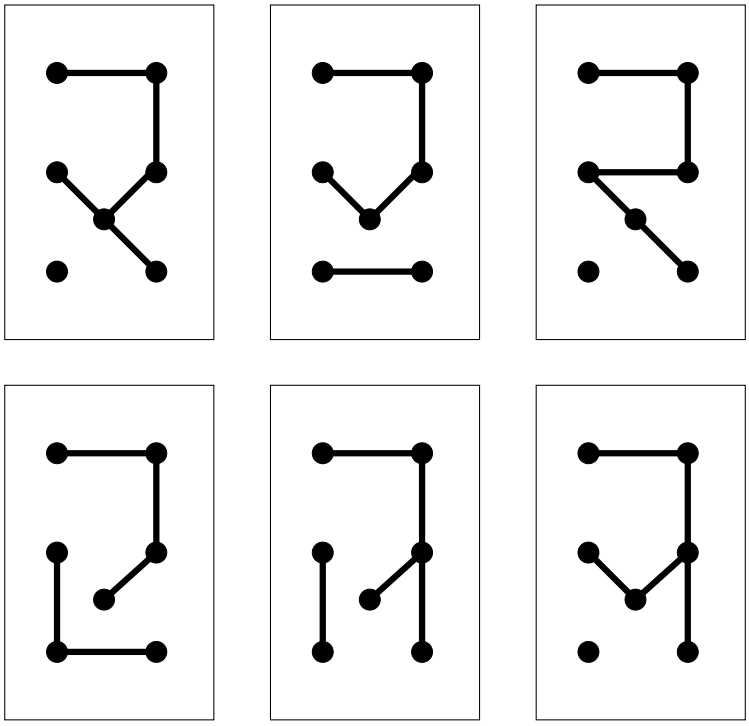

Reconstruct a graph from the following one edge deleted subgraphs.